Brown Bear - How Many 07?

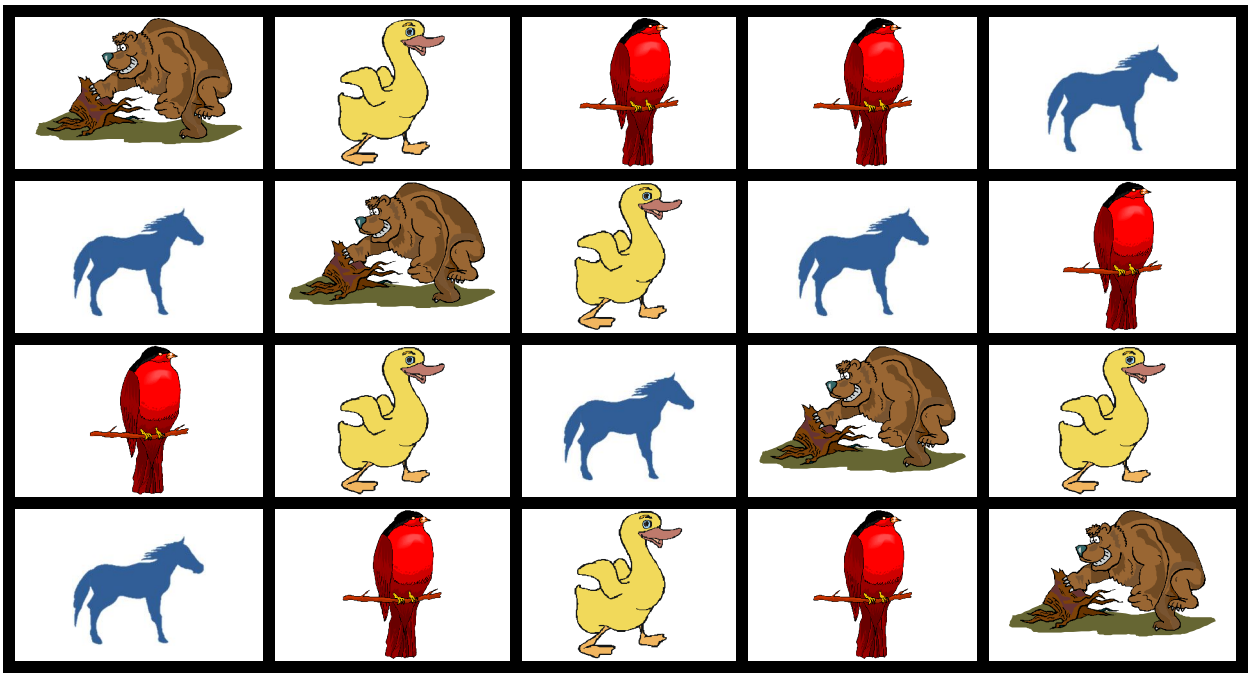

Count how many of each picture there are in the table below.

	How Many?
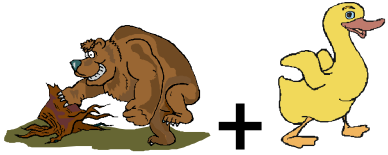	
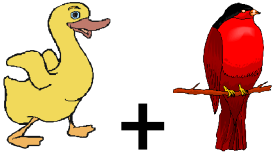	
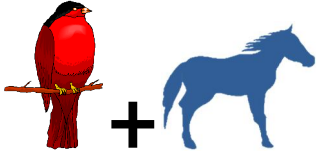	
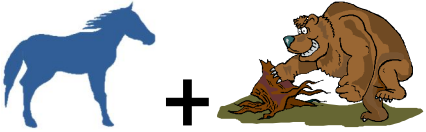	

© Seomra Ranga 2014 www.seomraranga.com

Brown Bear - How Many 08?

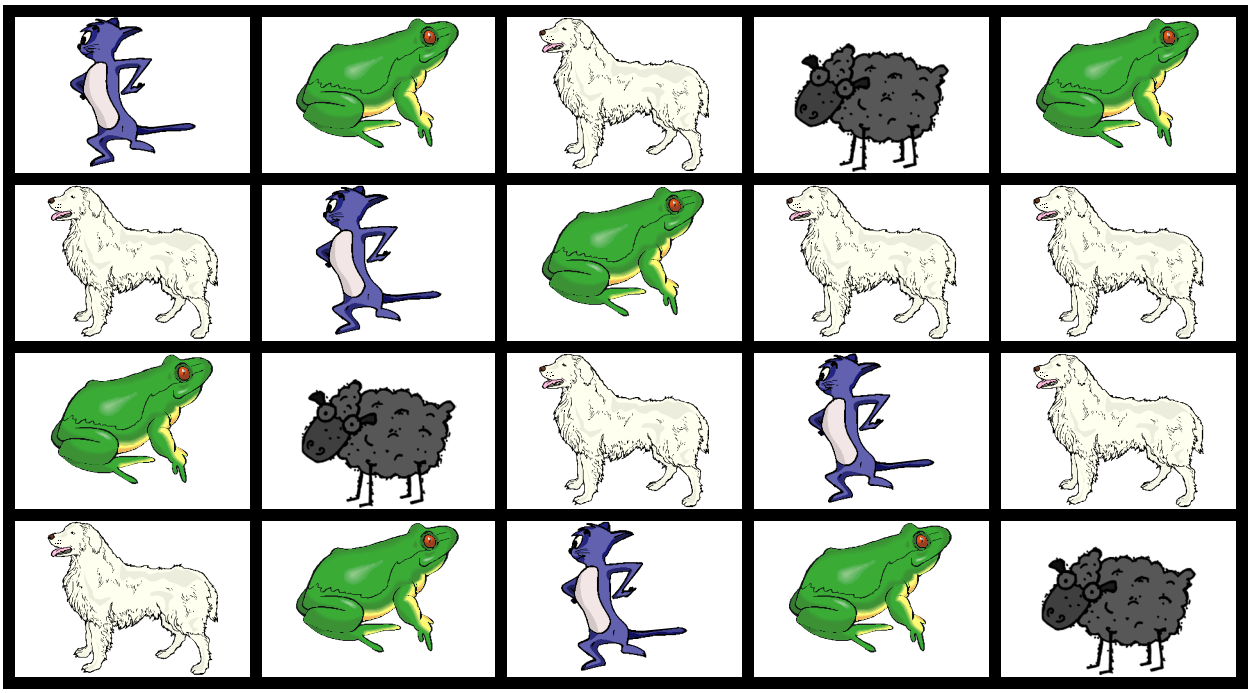

Count how many of each picture there are in the table below.

	How Many?
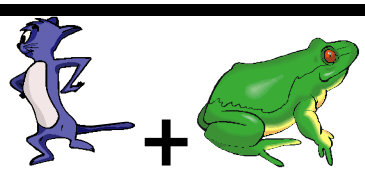	
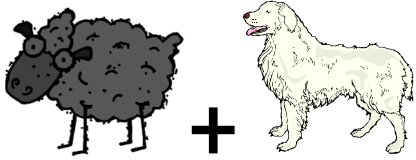	
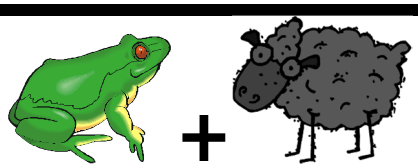	
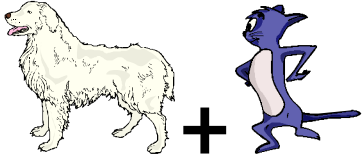	

© Seomra Ranga 2014 www.seomraranga.com

Brown Bear - How Many 09?

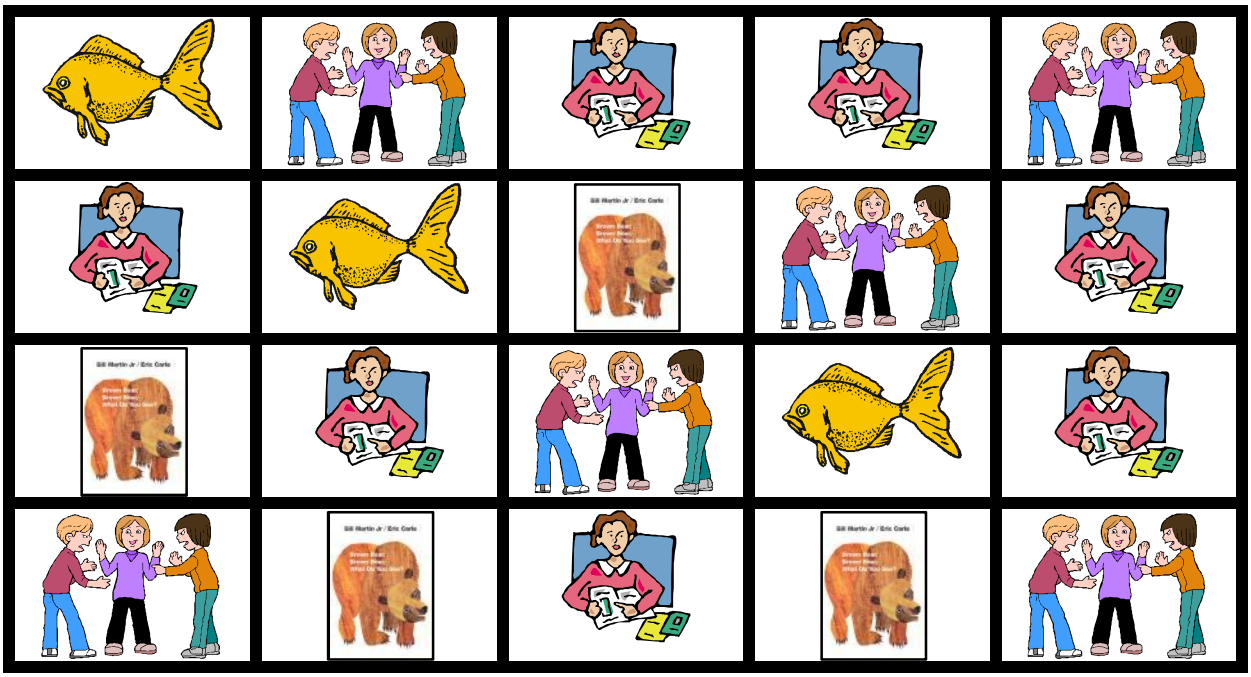

Count how many of each picture there are in the table below.

	How Many?
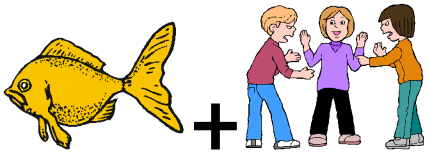	
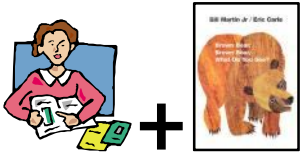	
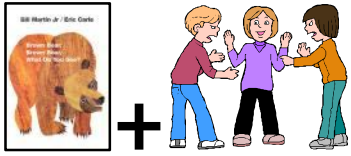	
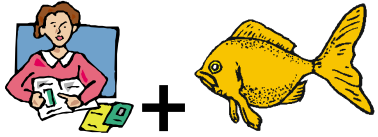	

© Seomra Ranga 2014 www.seomraranga.com

Brown Bear - How Many 10?

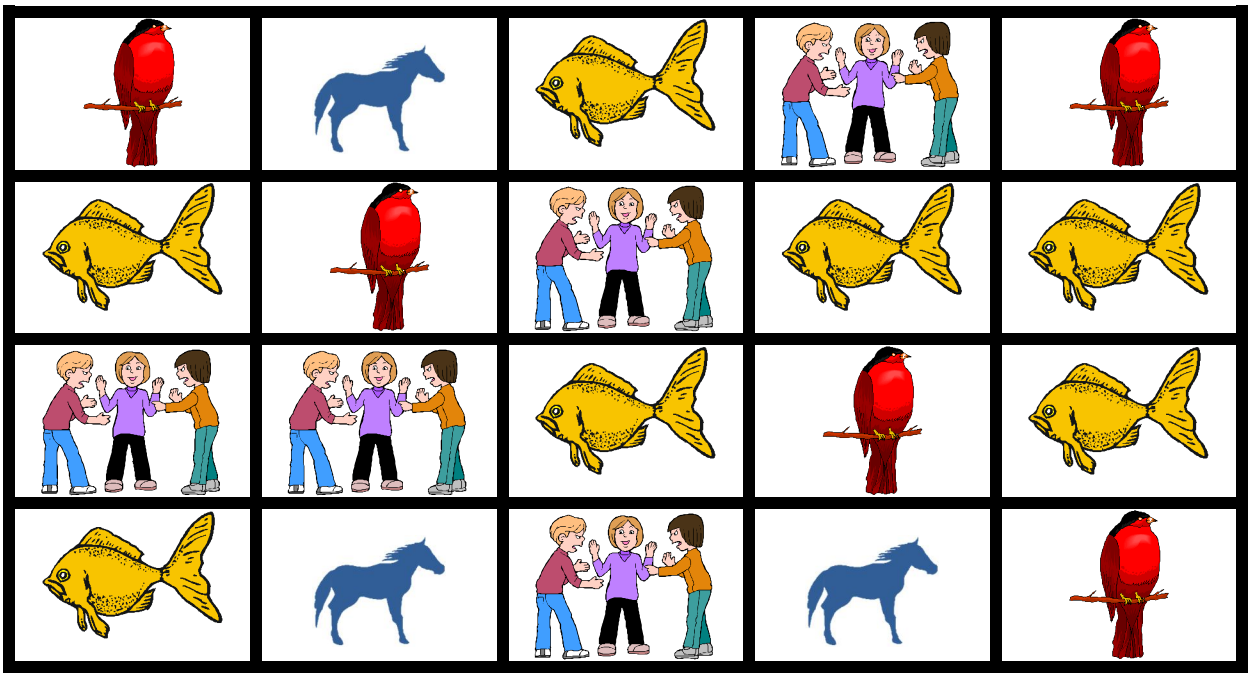

Count how many of each picture there are in the table below.

	How Many?
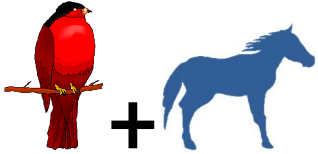	
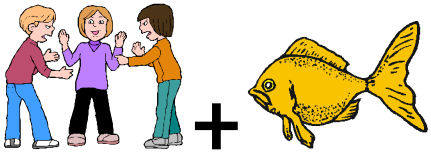	
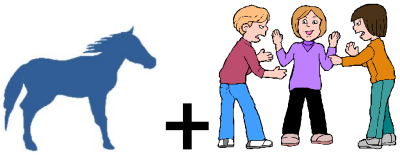	
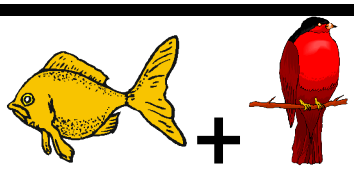	

© Seomra Ranga 2014 www.seomraranga.com

Brown Bear - How Many 11?

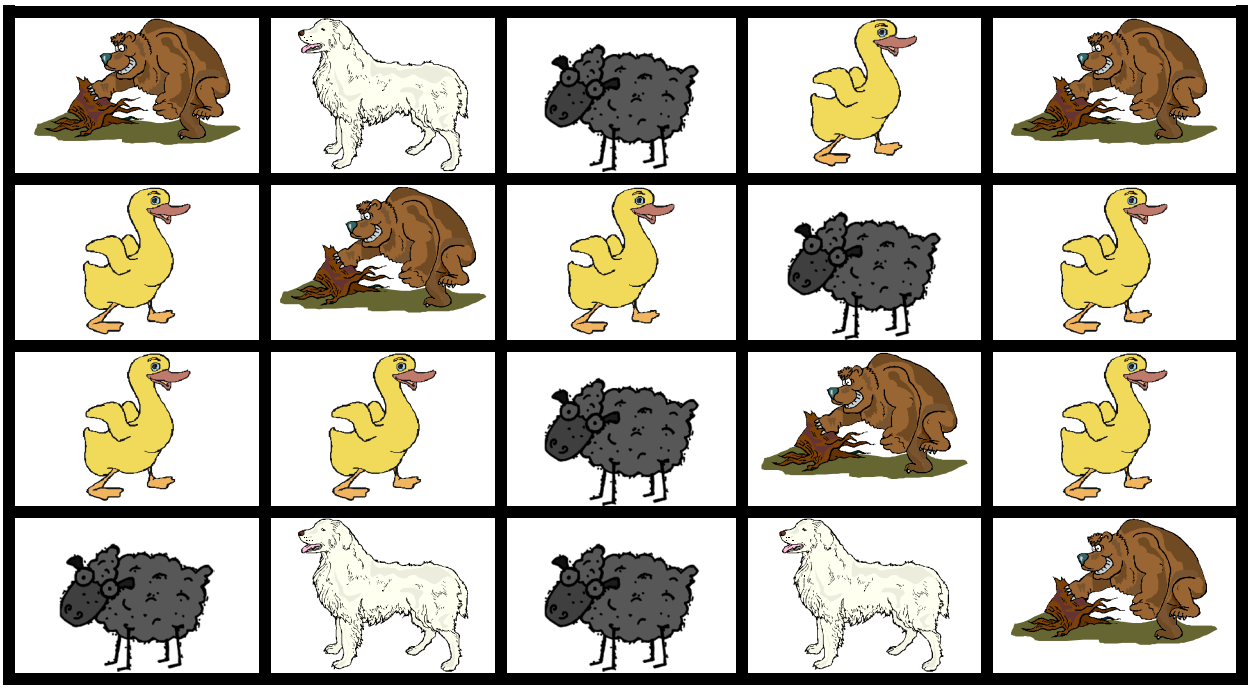

Count how many of each picture there are in the table below.

	How Many?
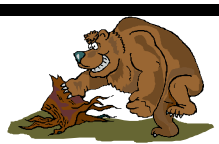	
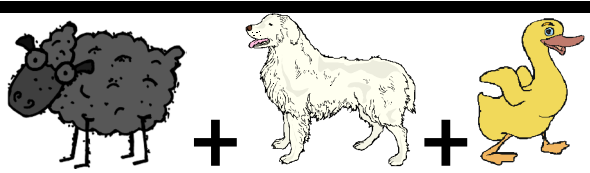	
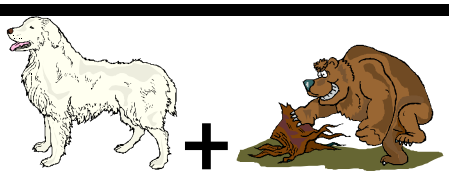	
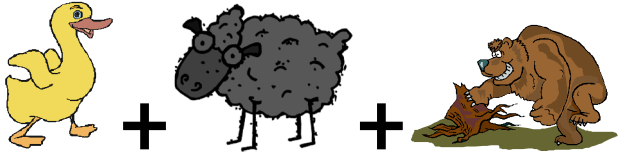	

© Seomra Ranga 2014 www.seomraranga.com

Brown Bear - How Many 12?

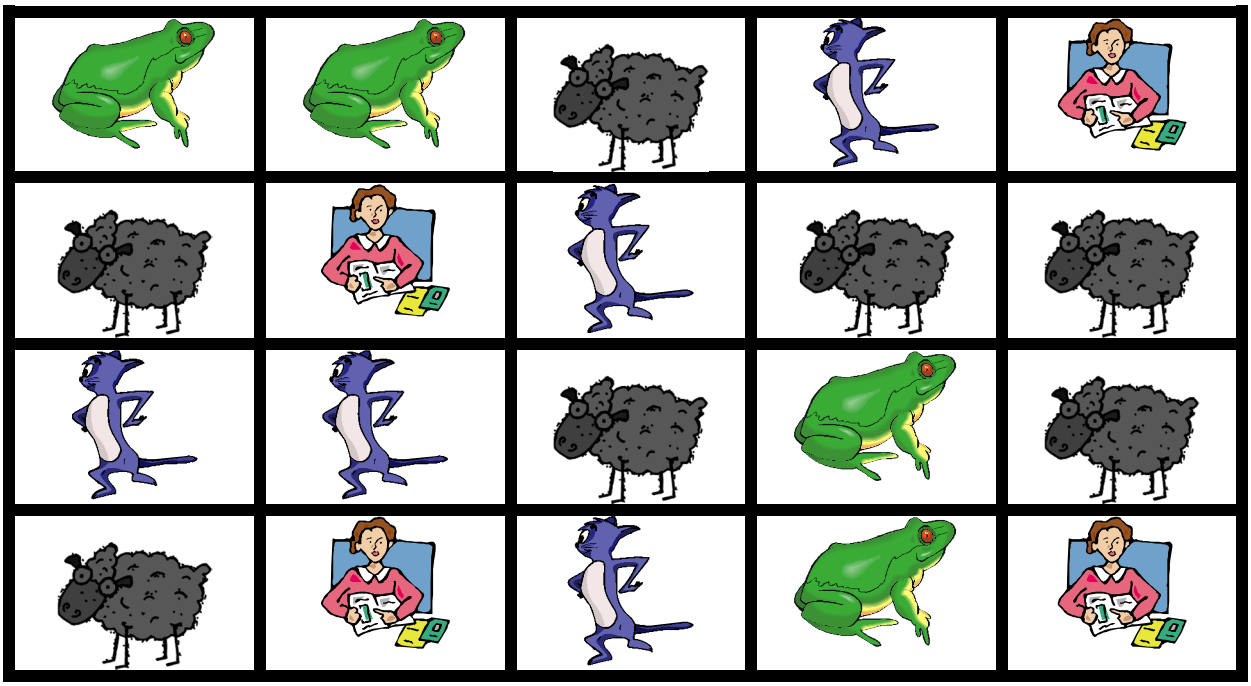

Count how many of each picture there are in the table below.

	How Many?
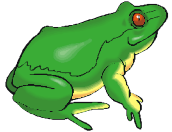	
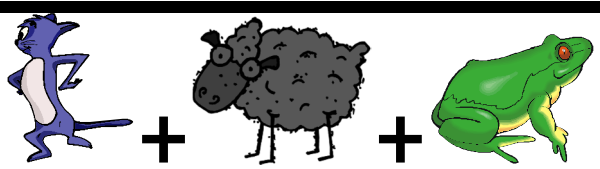	
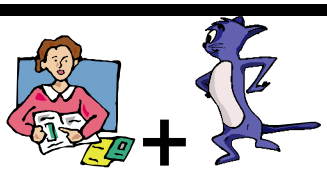	
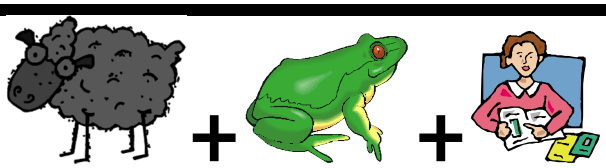	

© Seomra Ranga 2014 www.seomraranga.com